Find the Perimeter

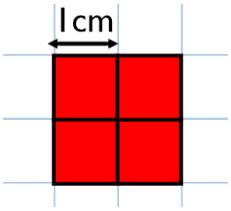

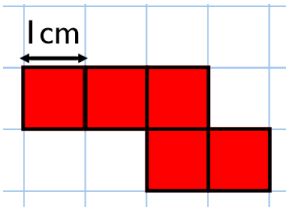

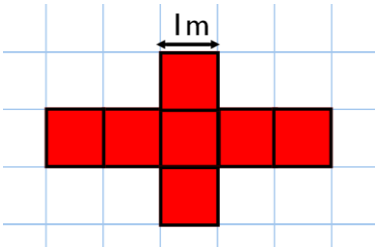

What is the perimeter of these shapes?

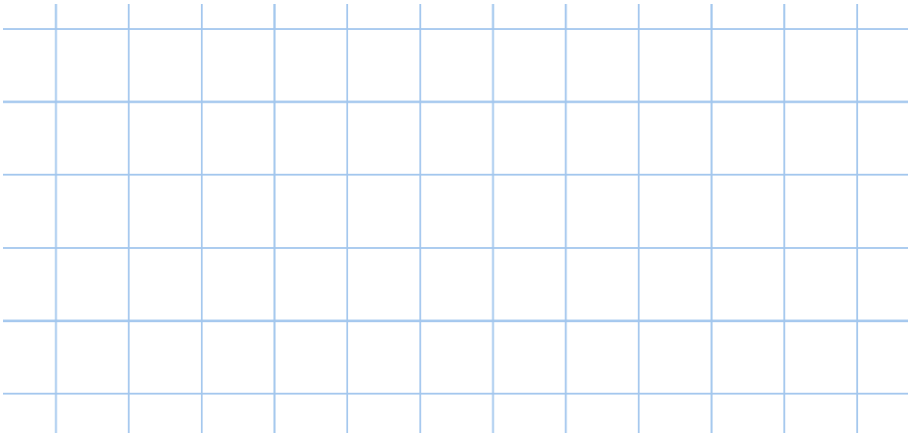

Can you draw 2 different rectilinear shapes with a perimeter of 12 cm?

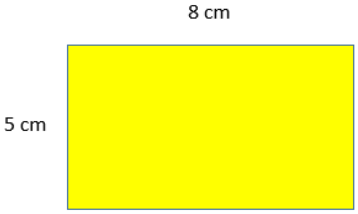

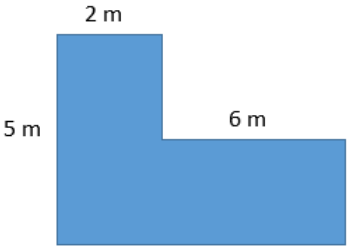

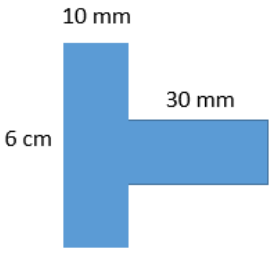

What is the perimeter of these shapes?

Show how you worked each one out.

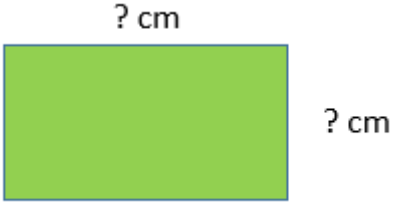

The perimeter of a rectangle is 20 cm.

What could the length and width of the rectangle be?

Find and draw 2 different possibilities.